Melodic and Harmonic Intervals

Melodic intervals have two notes that are played separately, one at a time.

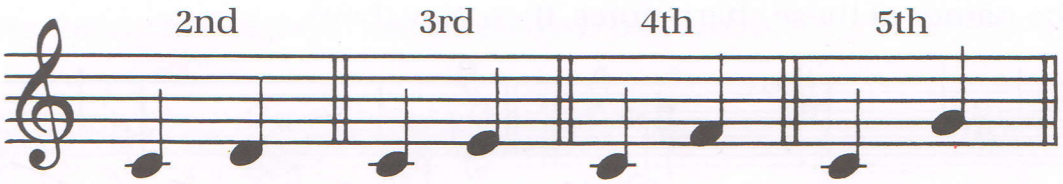

Harmonic intervals have two notes that are played together.

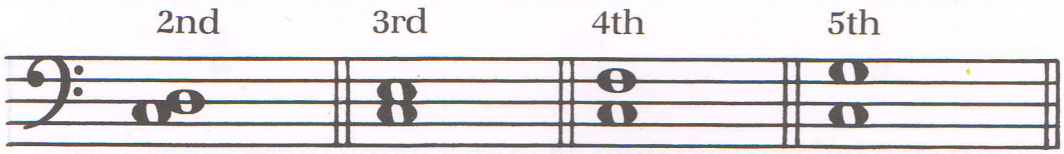

3.

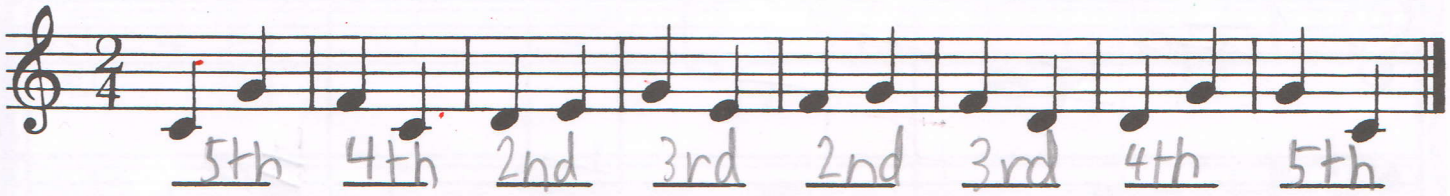

Write the names of these melodic intervals. Play and name these notes.

4.

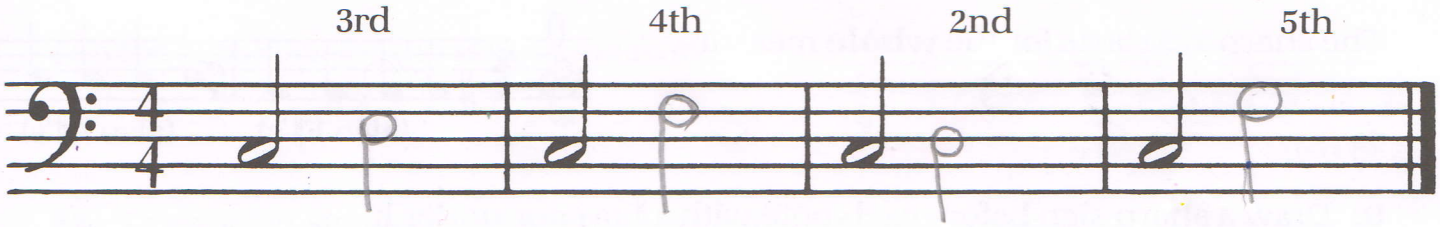

Draw a half note after the one given to form a melodic interval, then play each one.

5.

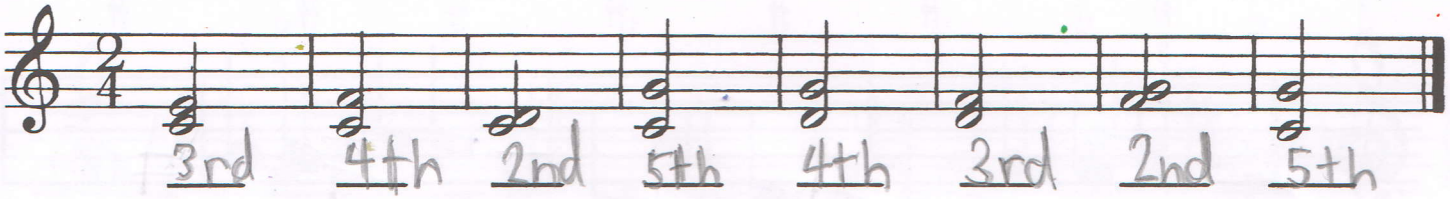

Write the names of these harmonic intervals, then play them.

6.

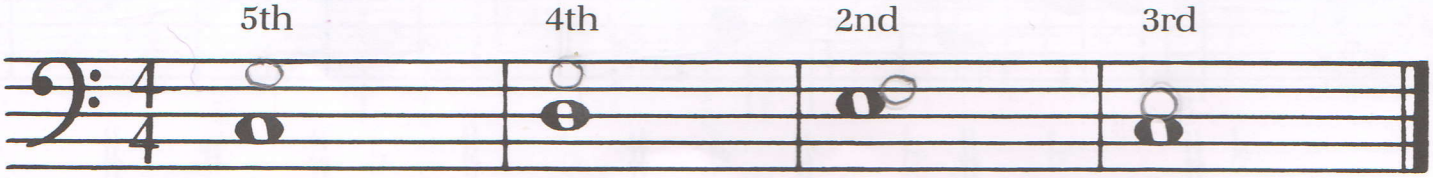

Draw a whole note above the one given to form a harmonic interval, then play each one.

Sharp Sign ♯

The **sharp sign** before a note means to play the next key to the **right**.

7. Write the names of these sharp notes, then play them.

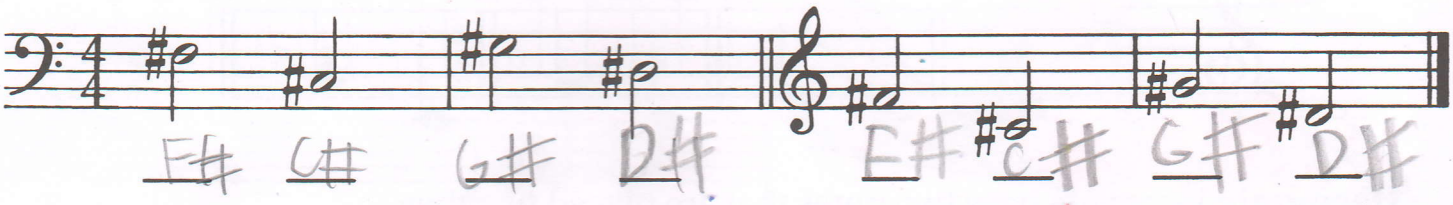

The "square" in the middle of the sharp sign is placed on a **line** or in a **space**.

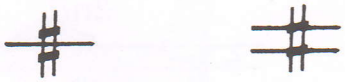

8. Draw a sharp sign before each note. Play and name these notes.

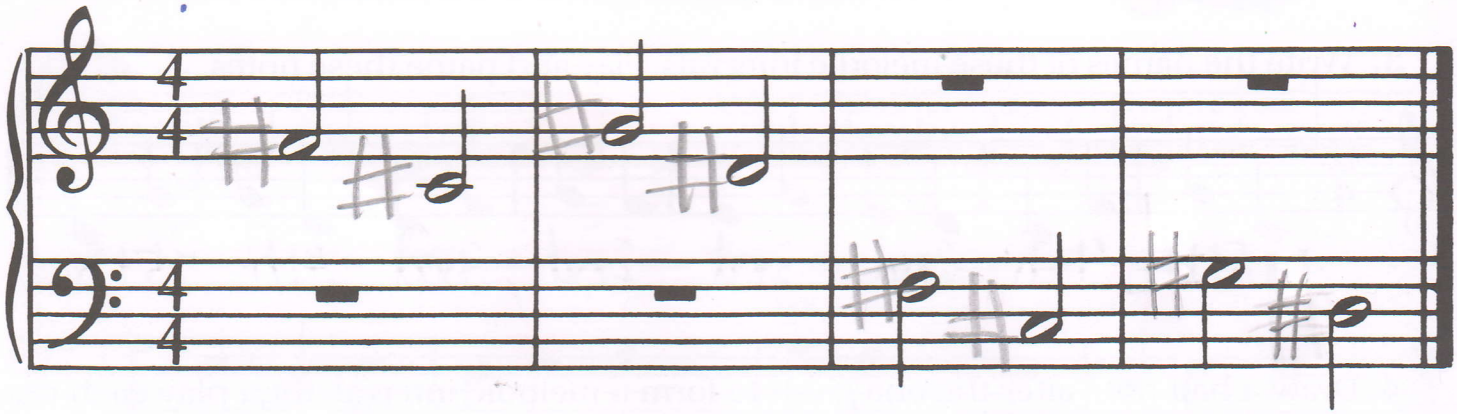

The sharp sign lasts for the **whole** measure.

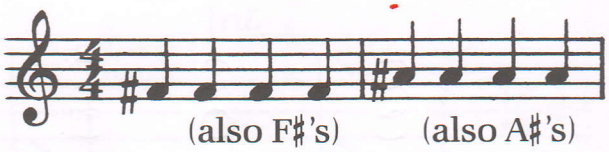

9.

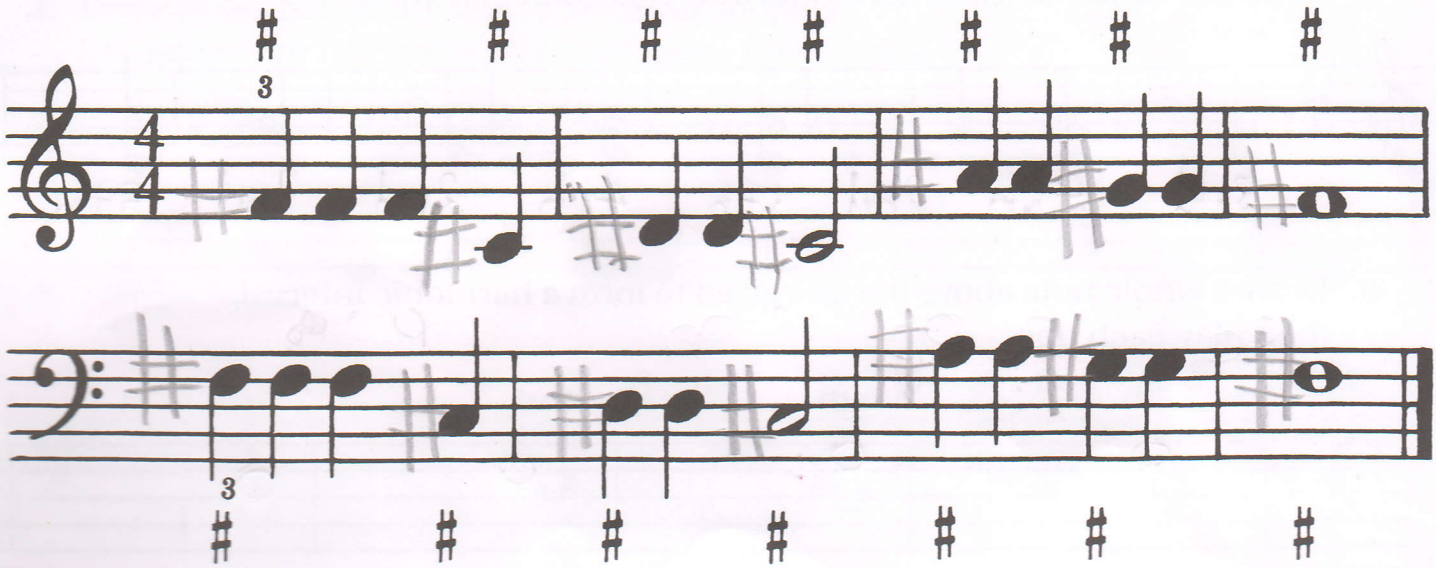

Draw a sharp sign before each note with a ♯ over or under it.
Play and name these notes.

Flat Sign ♭

The **flat sign** before a note means to play the next key to the **left**.

10. Write the names of these flat notes, then play them.

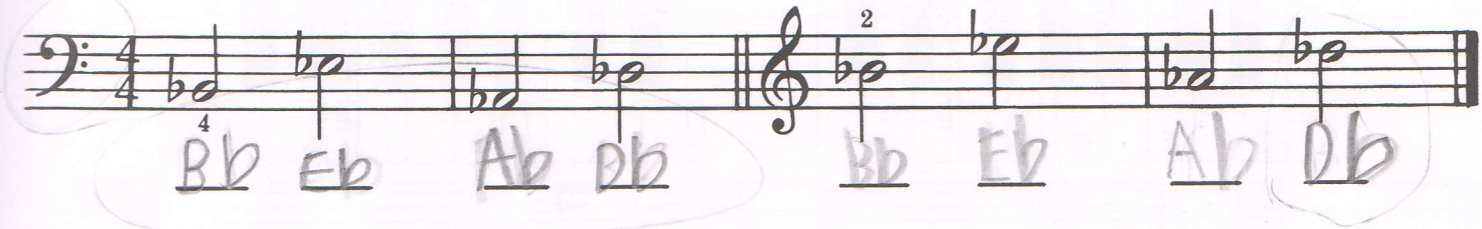

The "round" part of the flat is placed on a **line** or in a **space**.

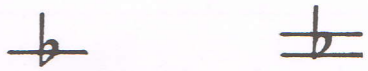

11. Draw a flat sign before each note. Play and name these notes.

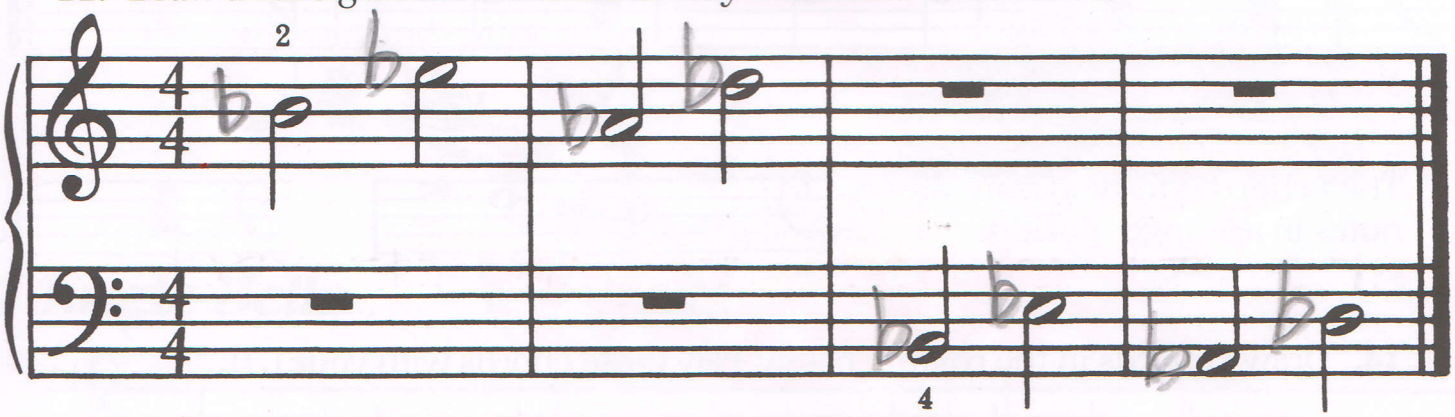

The flat sign lasts for the **whole** measure.

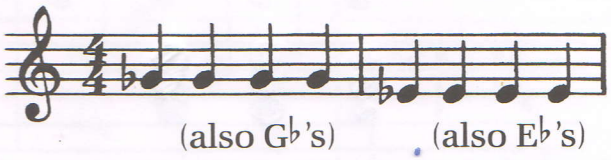

12.

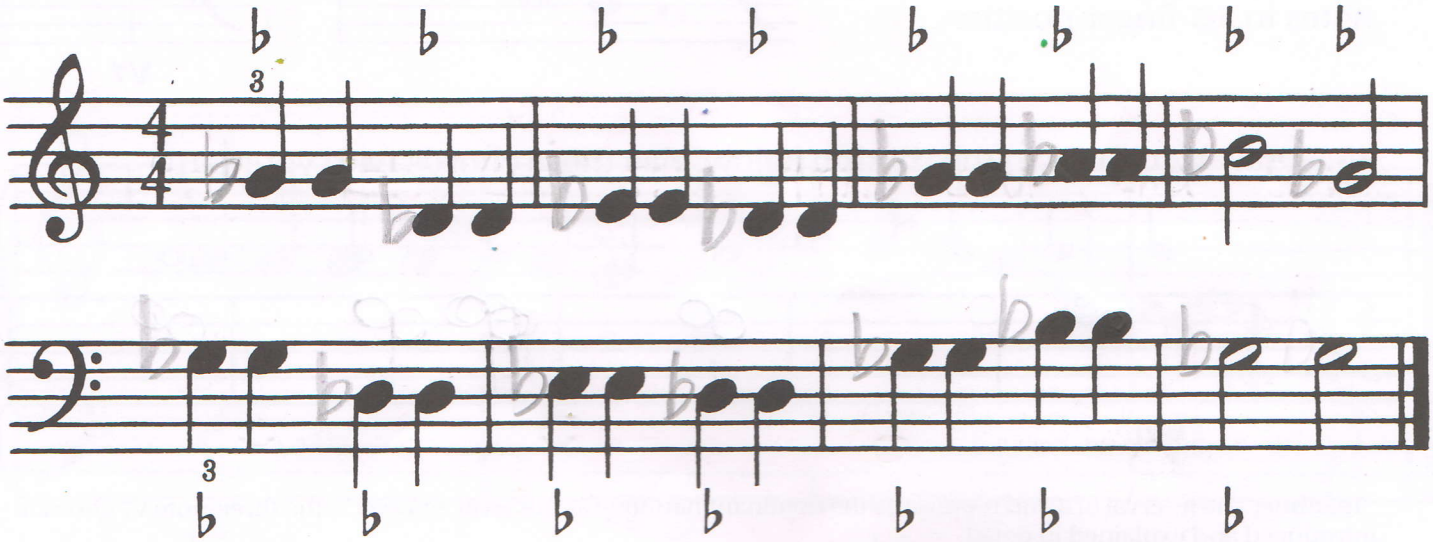

Draw a flat sign before each note with a ♭ over or under it.
Play and name these notes.