Unit 11: Steps and Skips on the Keyboard and Staff

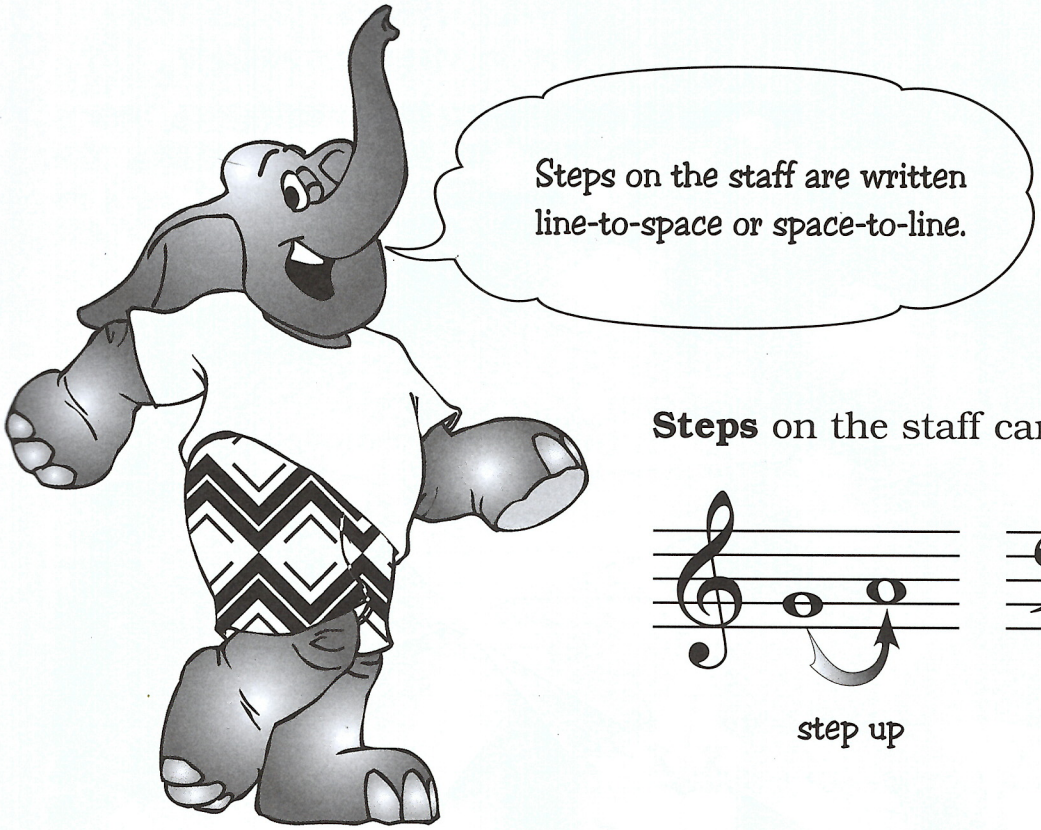

Steps on the staff can move *up* or *down*.

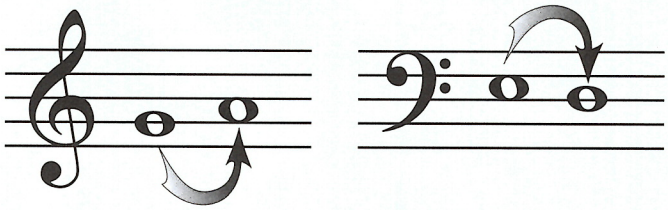

step up step down

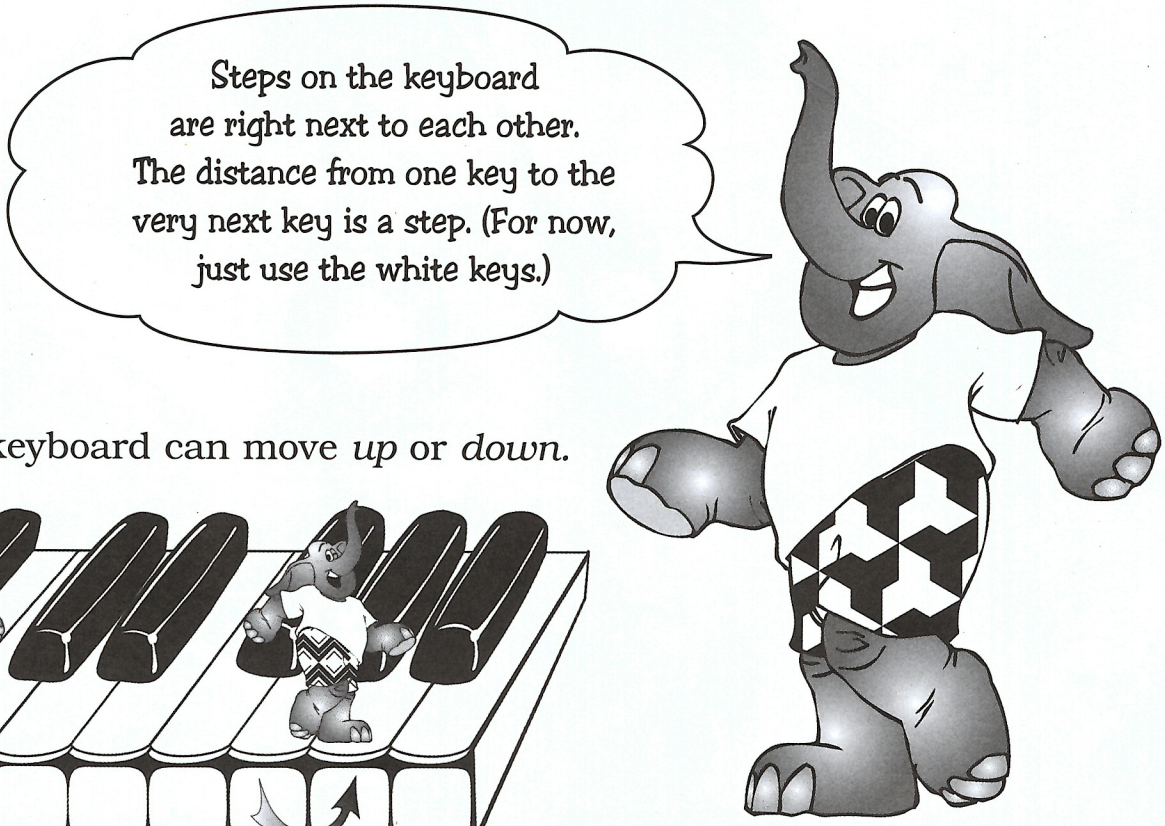

Steps on the keyboard can move *up* or *down*.

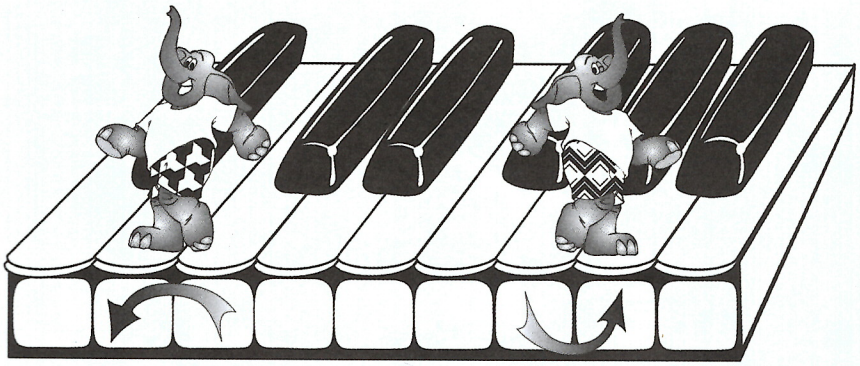

step down step up

Colorful Steps and Skips

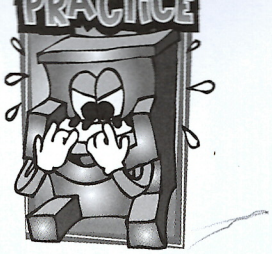

1.

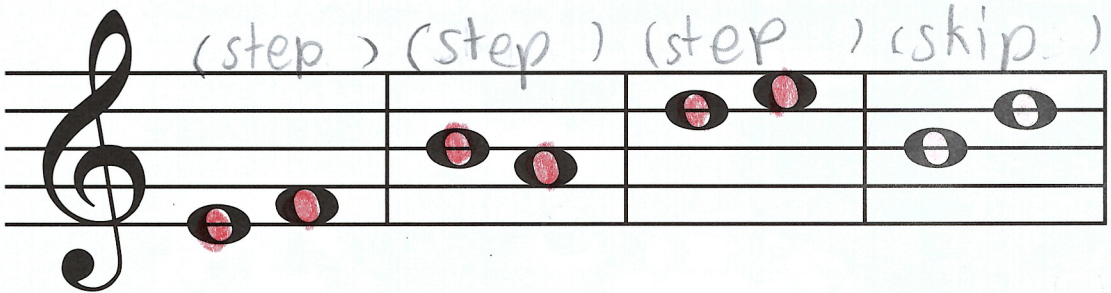

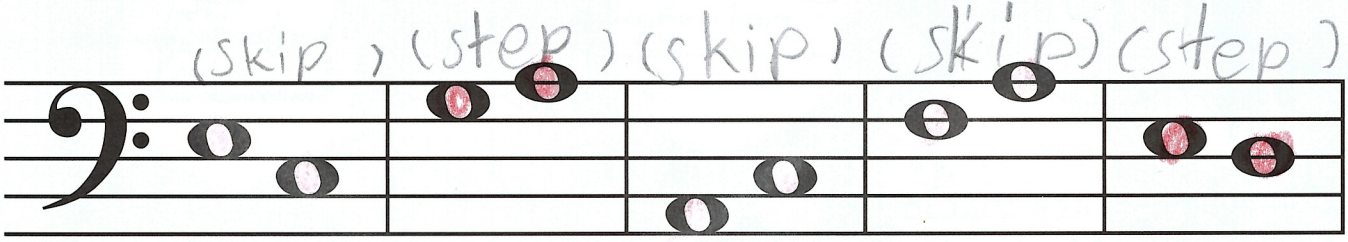

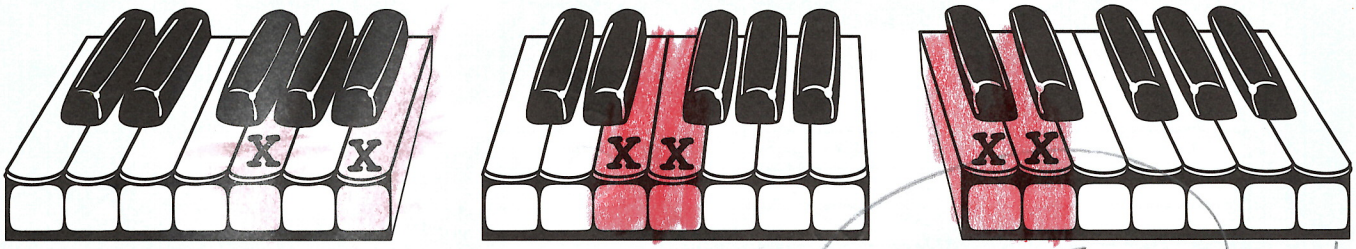

Color the steps red on the staffs and keyboards below.

(skip) (step) ~~(skip)~~ step

2. Color the skips purple on the staffs and keyboards below.

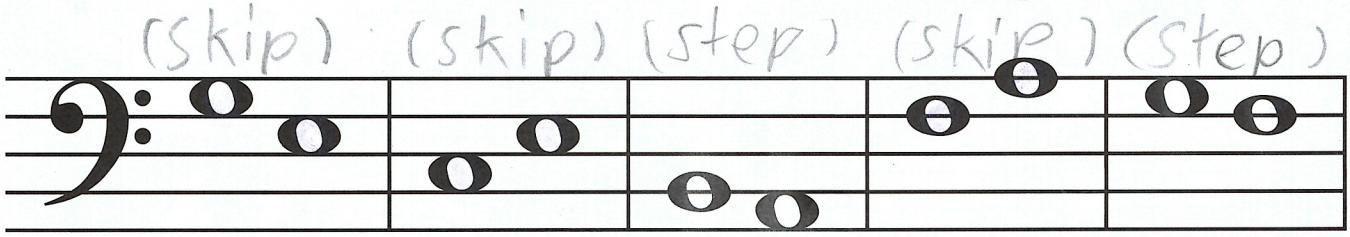

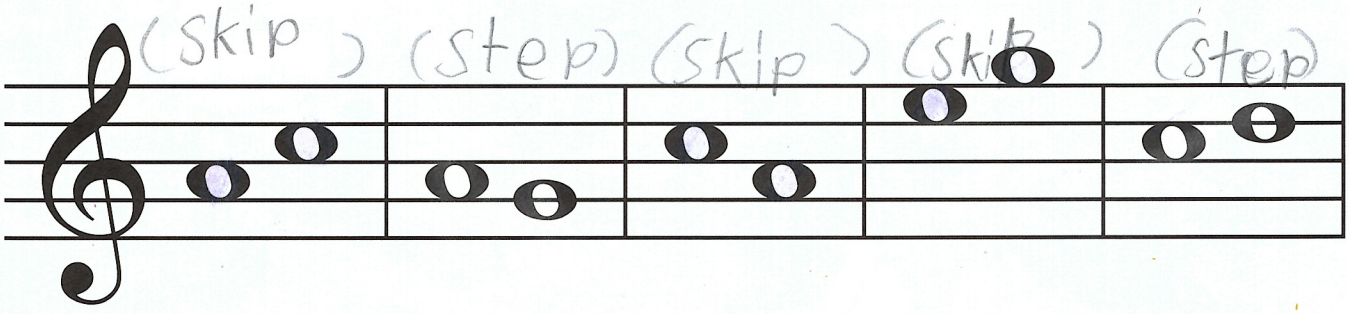

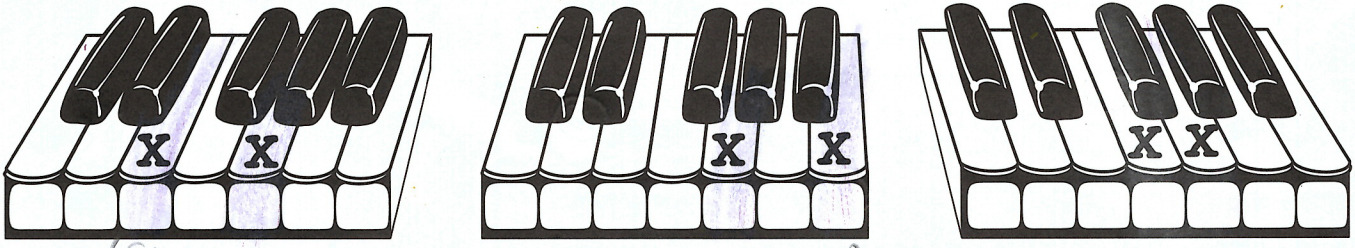

(skip) (skip) (step)

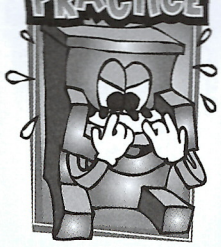

Steps and Skips Practice

1.

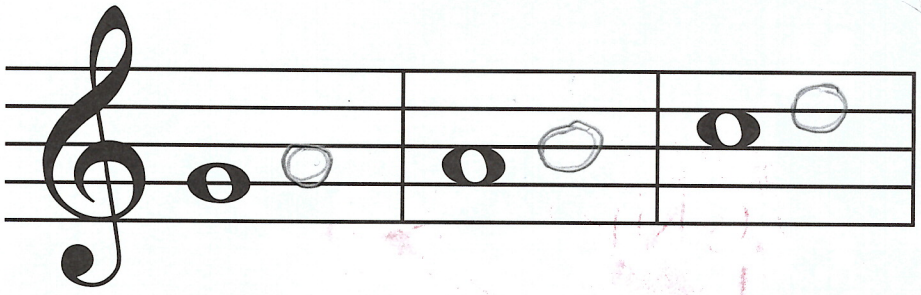

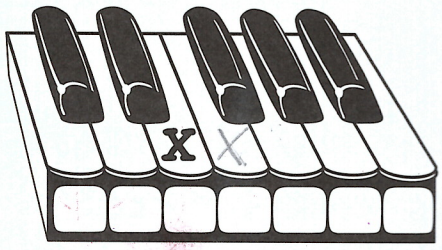

Draw the notes that are a step up from the given notes on the staff. Mark the white key that is a step up from the given key on the keyboard.

2.

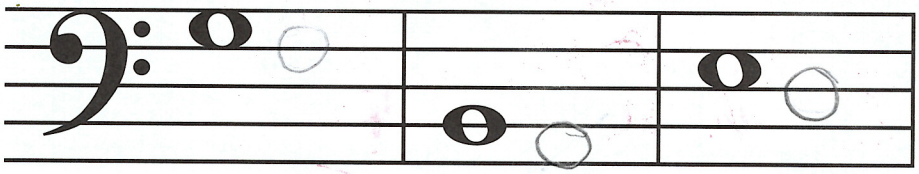

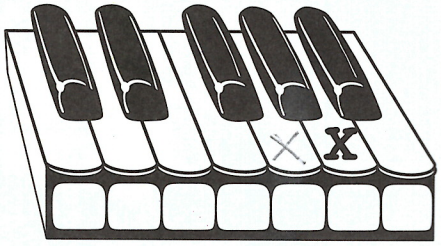

Draw the notes that are a step down from the given notes on the staff. Mark the white key that is a step down from the given key on the keyboard.

3.

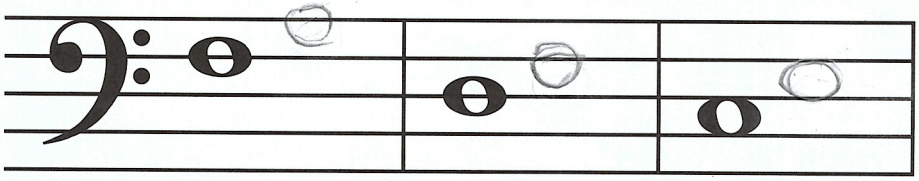

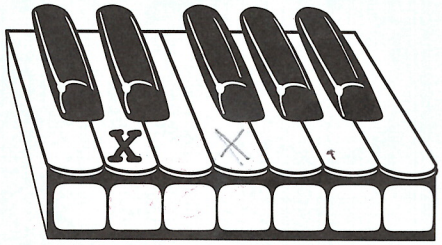

Draw the notes that are a skip up from the given notes on the staff. Mark the white key that is a skip up from the given key on the keyboard.

4.

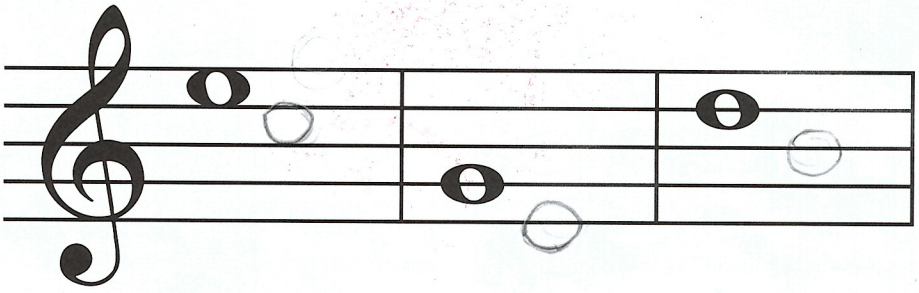

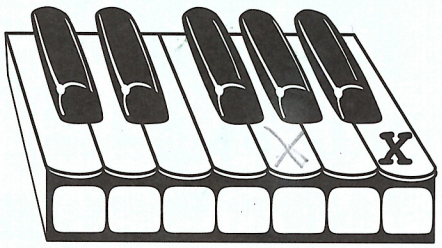

Draw the notes that are a skip down from the given notes on the staff. Mark the white key that is a skip down from the given key on the keyboard.

Picking Apples

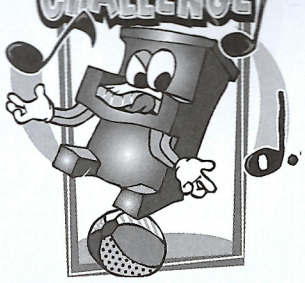

1.

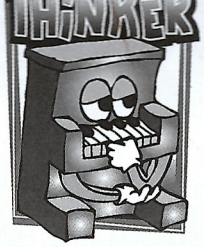

Color the apples that should be gathered into the "steps basket" green.

2. Color the apples that should be gathered into the "skips basket" red.

STEPS

SKIPS

Fun with Friends

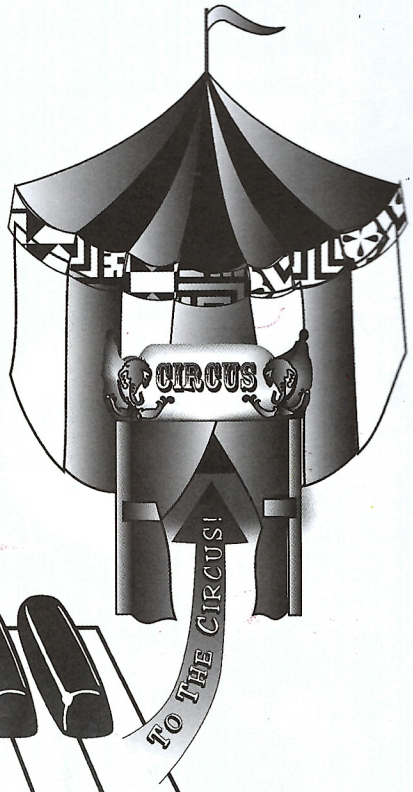

1.

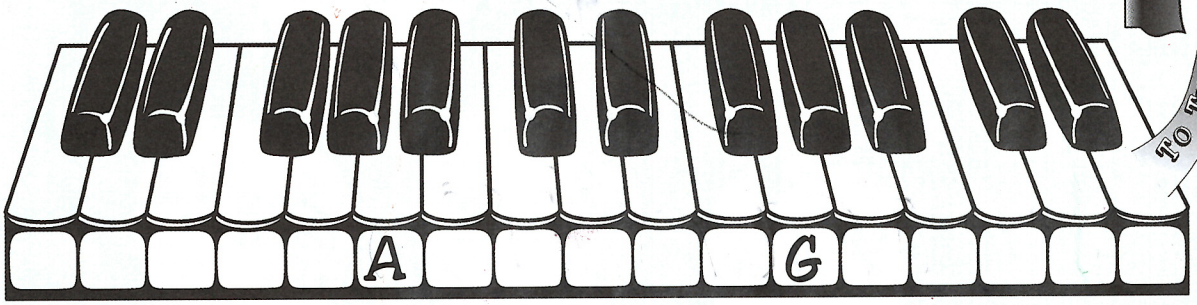

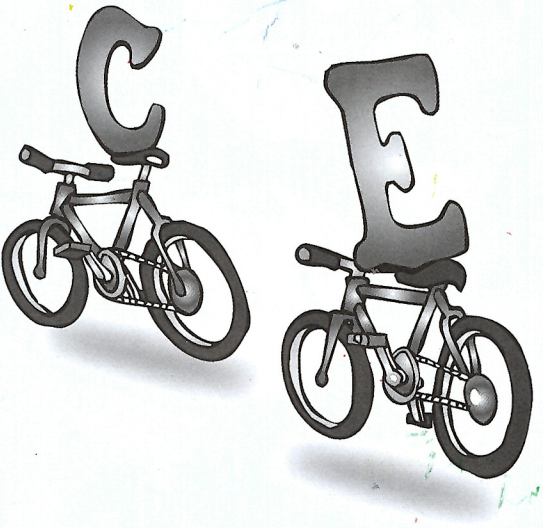

G and his dad are going to the circus. ***G's*** dad said that ***G's*** friend ***A*** could go with them. ***G*** can only move by steps on the white keys. How many steps will it take ***G*** to go down to pick up ***A*** and then step back up to the circus?

It will take 17 steps.

2.

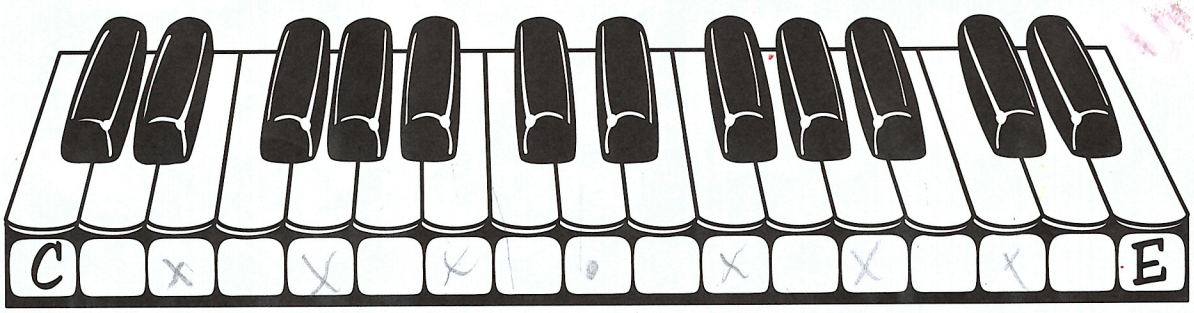

C and ***E*** like to race on their bicycles. They can only move by skips on the white keys. Every time ***C*** skips up, E skips down. Name the note where they get together to begin the bicycle race.

The race begins on: D