Unit 9: Guideposts - Ledger Line G and Ledger Line F

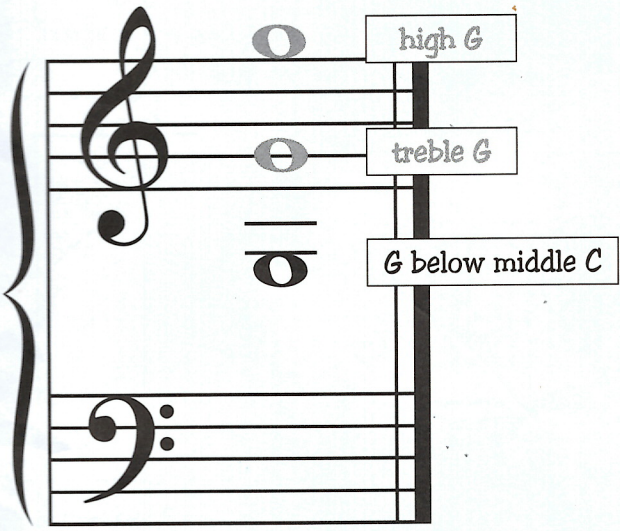

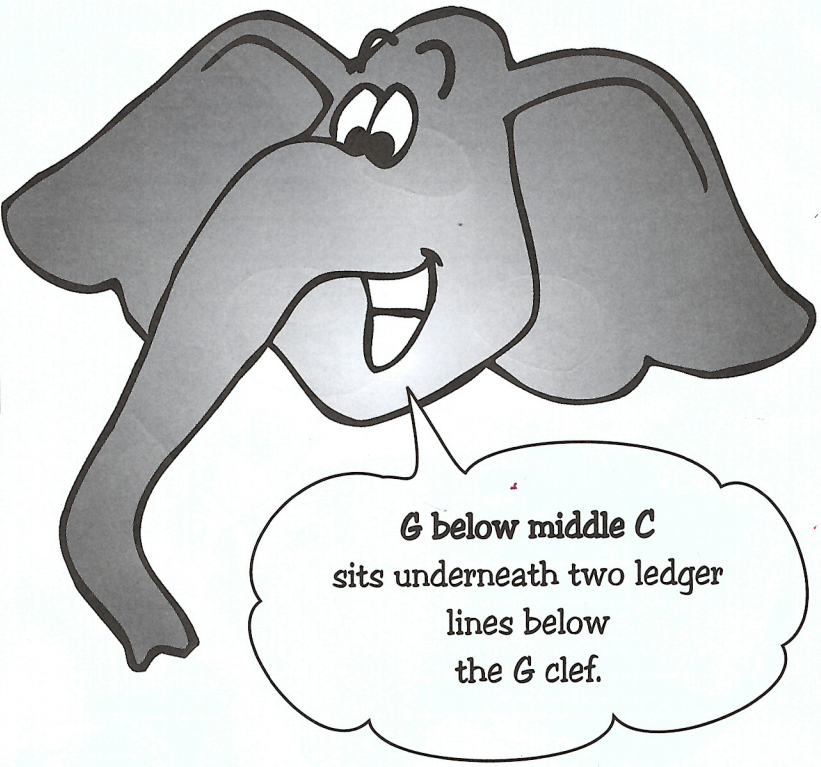

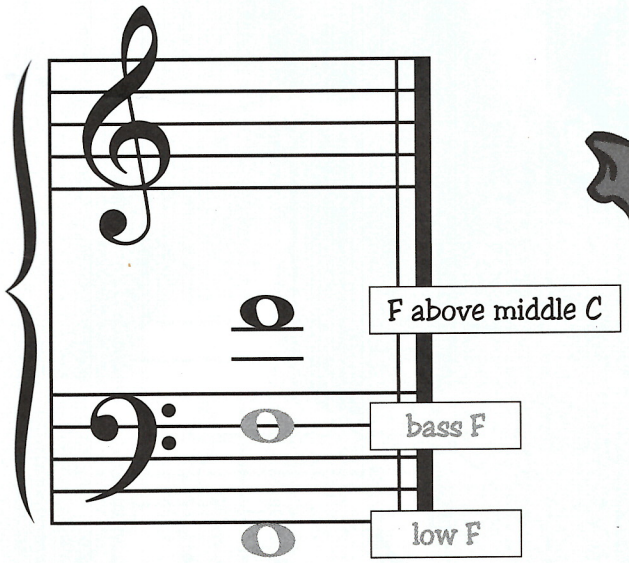

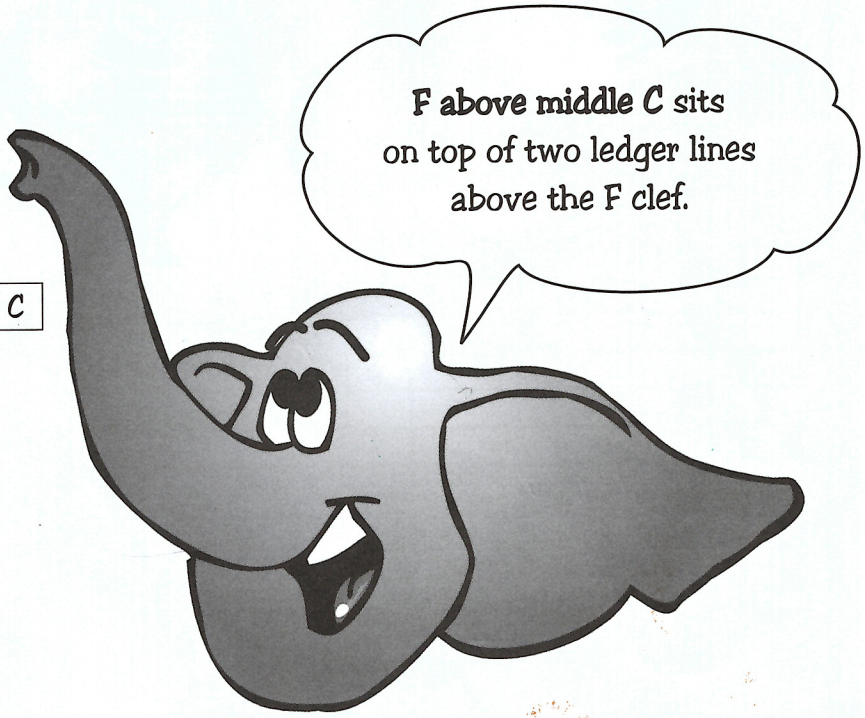

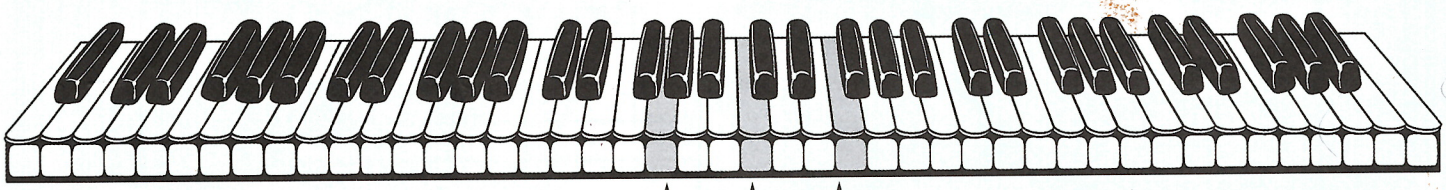

G below middle C **middle C** F above middle C

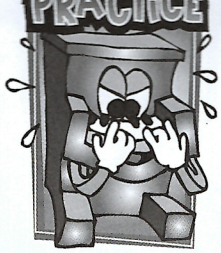

THE SEARCH IS ON!

Trampline

1. Circle all the **G**'s below middle **C**.
2.

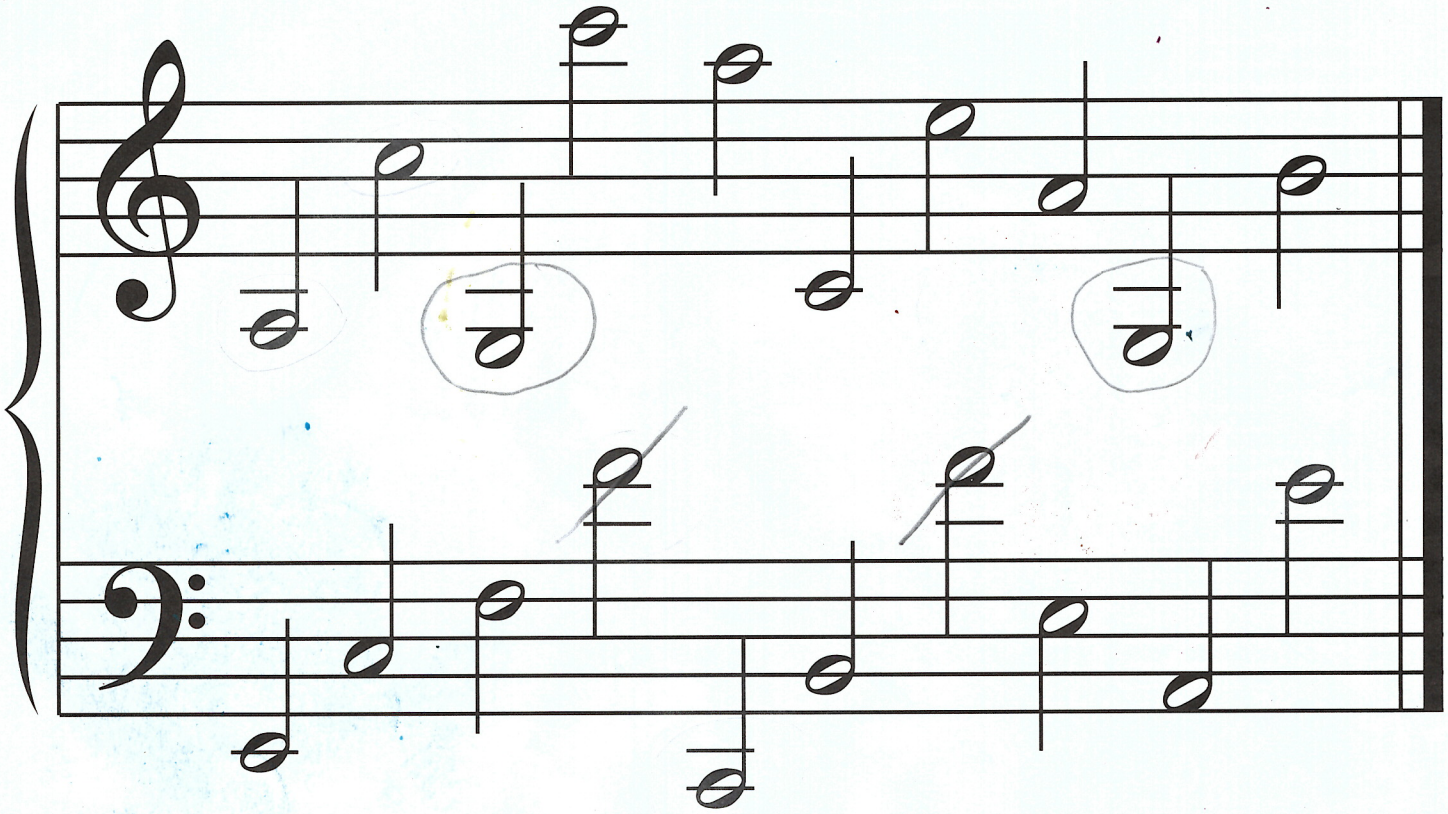

Cross out all the **F**'s above middle **C**.

3.

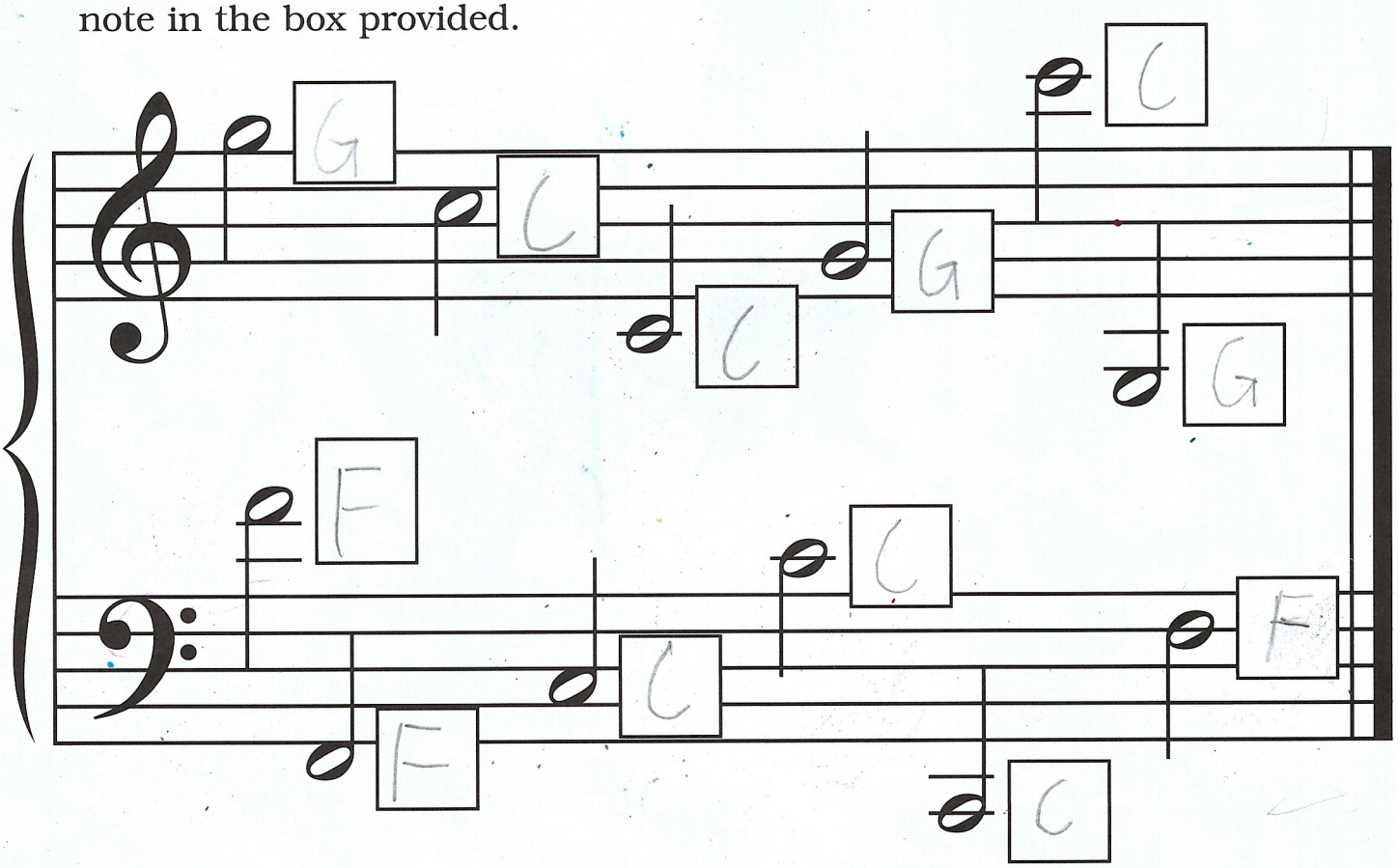

These are all the notes you have learned. Write the letter name of each note in the box provided.

Something's Fishy!

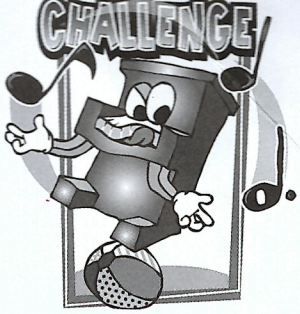

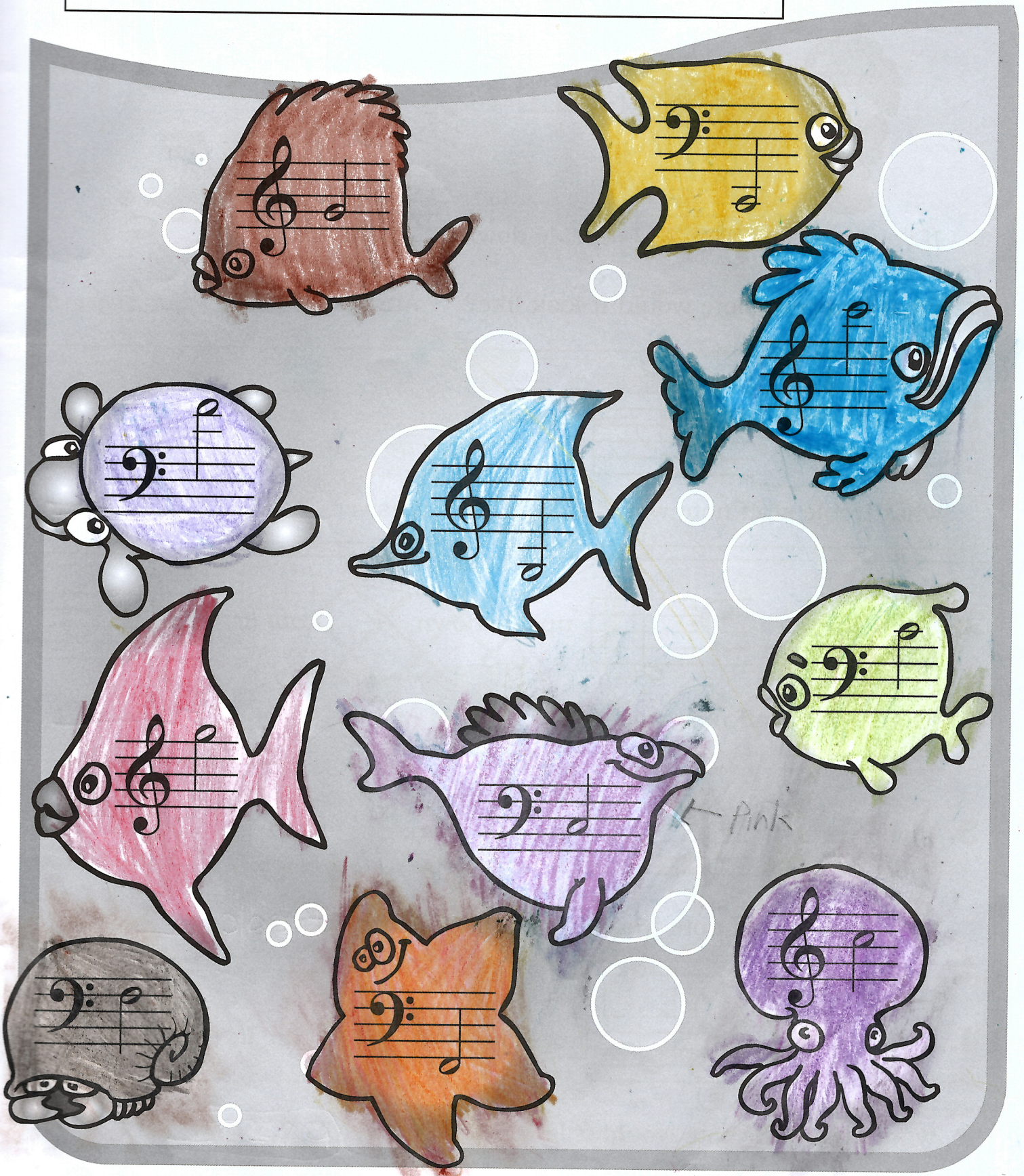

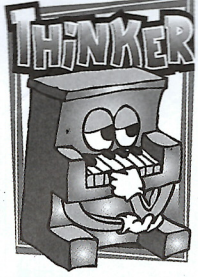

Color these sea creatures according to their note names.

High C blue	Bass C pink	Bass F black
Low C yellow	Low F orange	G below middle C light blue
Middle C green	High G red	F above middle C light purple
Treble C purple	Treble G brown	

Totally Upside Down!

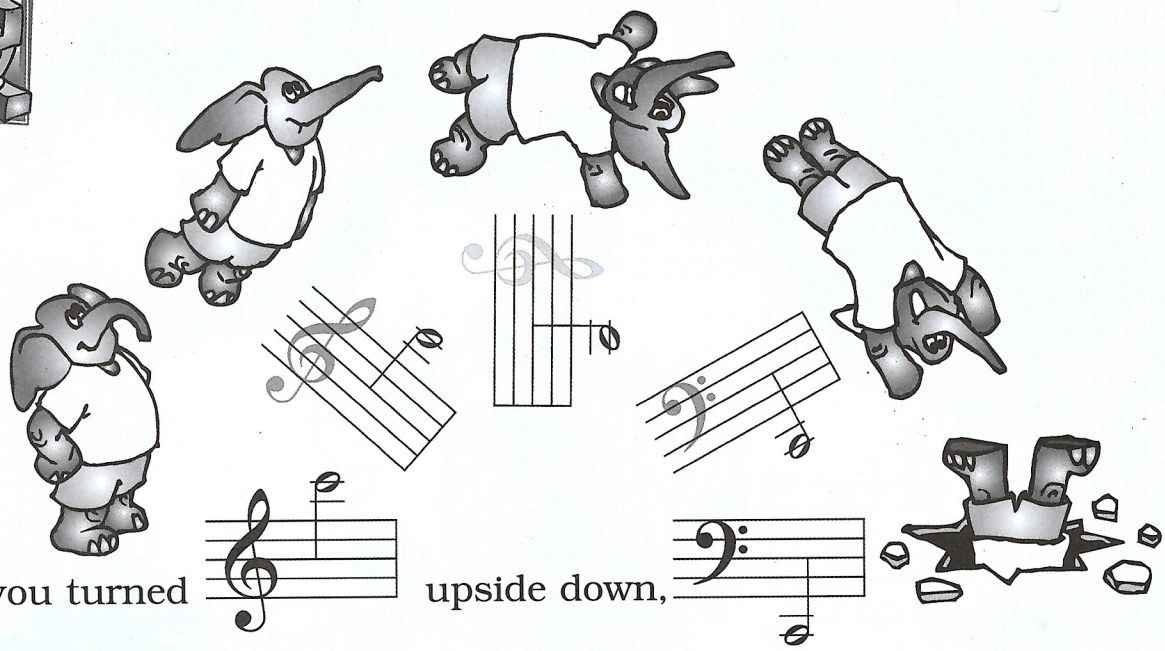

If you turned upside down,

what bass clef note would it look like? Answer: Low C

1. If you turned 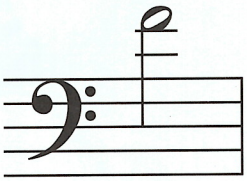 upside down, *Draw it:* 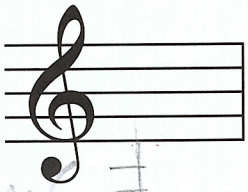

what treble staff note would it look like? Answer G below

2. If you turned 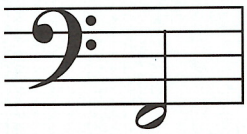 upside down, *Draw it:* 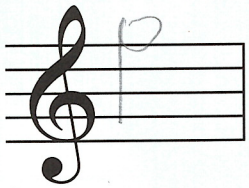

what treble staff note would it look like? Answer high G

3. If you turned 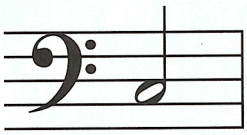 upside down, *Draw it:* 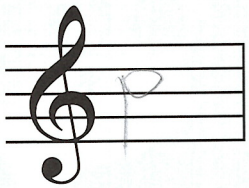

what treble staff note would it look like? Answer treble C

4. If you turned 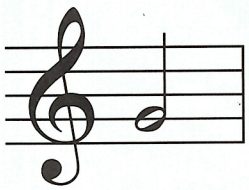 upside down, *Draw it:* 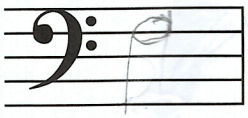

what bass staff note would it look like? Answer bass F